數一數有幾個(20以內)

姓名: _____ 日期: _____ 分數: _____

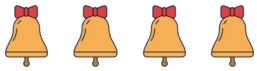	=	
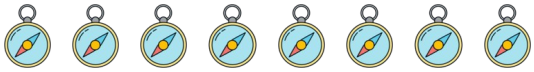	=	
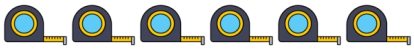	=	
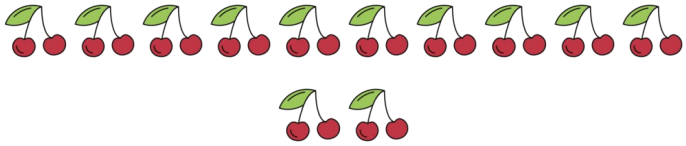	=	
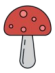	=	
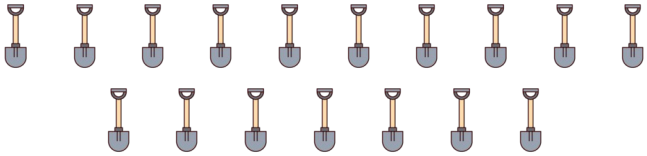	=	
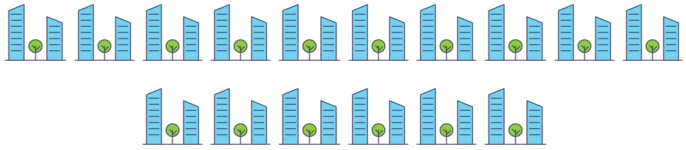	=	
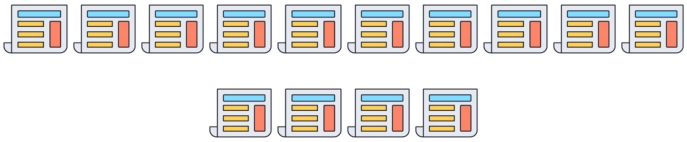	=	
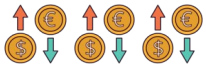	=	
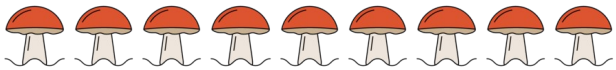	=	

數一數有幾個(20以內)

姓名: _____ 日期: _____ 分數: _____

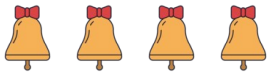	=	4
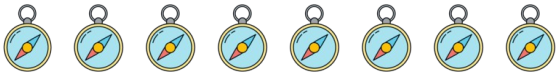	=	8
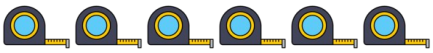	=	6
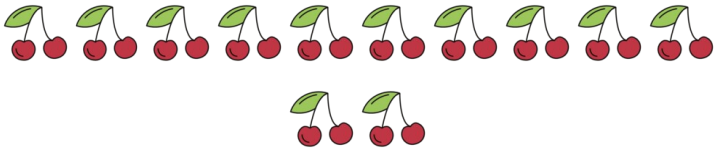	=	12
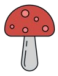	=	1
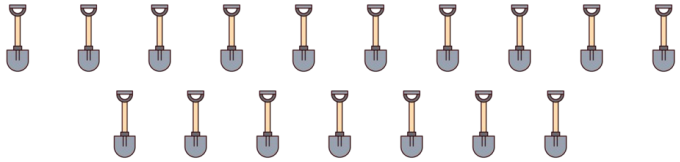	=	17
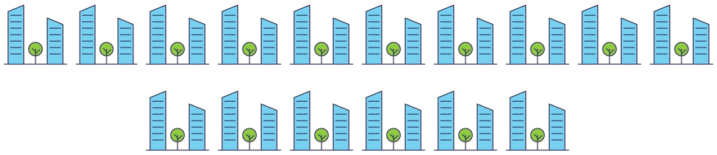	=	16
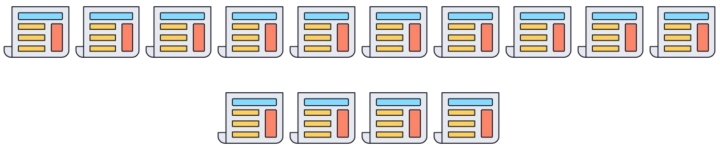	=	14
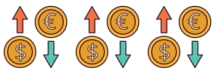	=	3
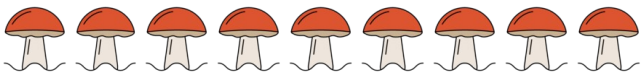	=	9