Räkna siffrorna 1 till 20

namn: _____ Datum: _____ Poäng: _____

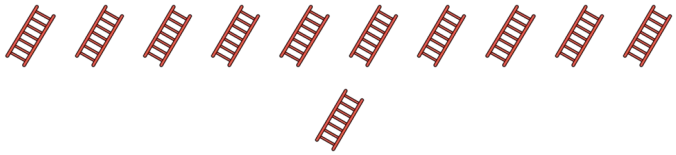	=	
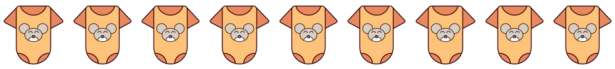	=	
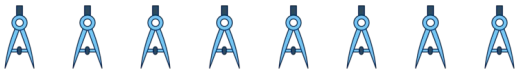	=	
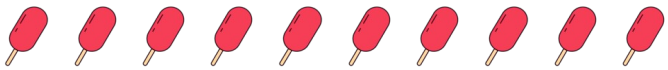	=	
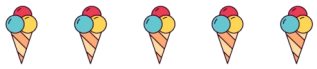	=	
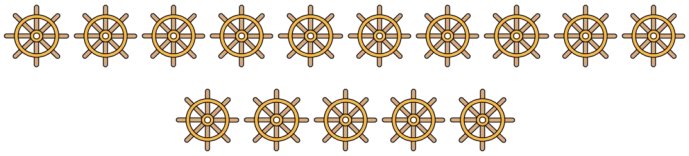	=	
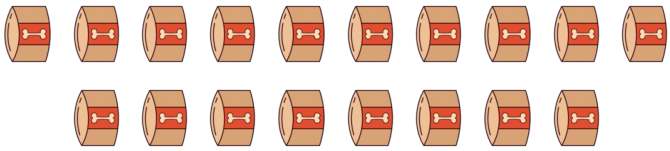	=	
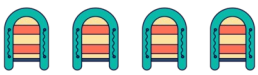	=	
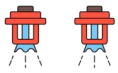	=	
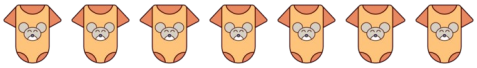	=	

Räkna siffrorna 1 till 20

namn: _____ Datum: _____ Poäng: _____

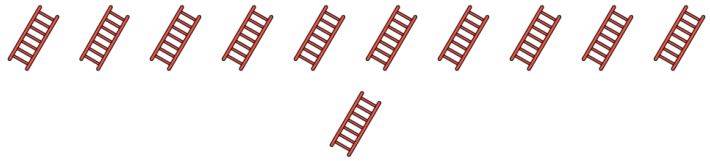	=	11
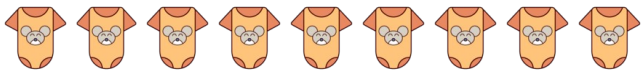	=	9
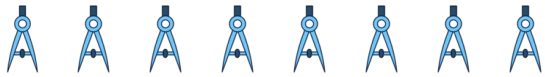	=	8
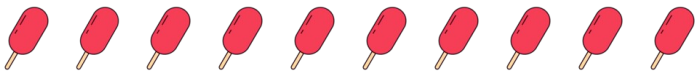	=	10
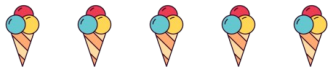	=	5
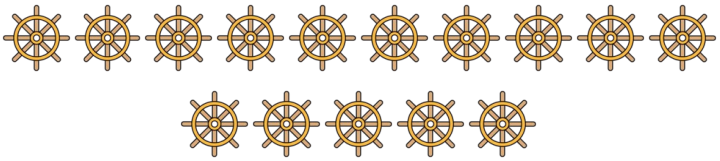	=	15
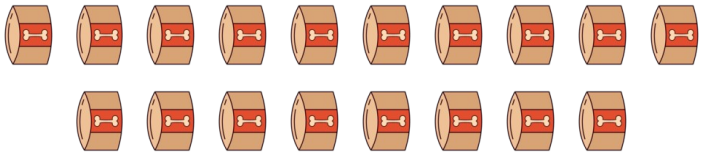	=	18
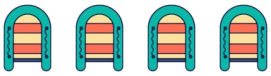	=	4
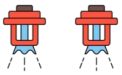	=	2
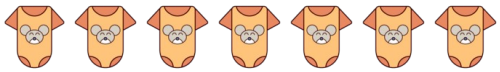	=	7