Telle tall 1 til 5

StudentName: _____ ExamDate: _____ ExamScore: ____

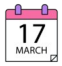	=	
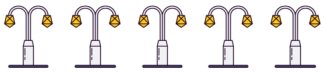	=	
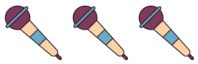	=	
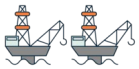	=	
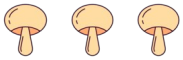	=	
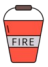	=	
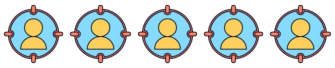	=	
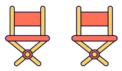	=	
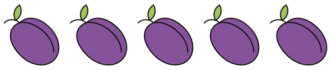	=	
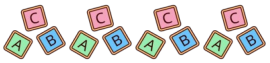	=	

Telle tall 1 til 5

StudentName: _____ ExamDate: _____ ExamScore: ____

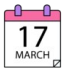	=	1
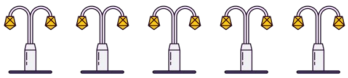	=	5
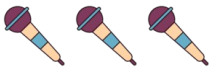	=	3
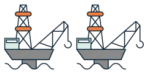	=	2
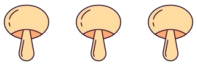	=	3
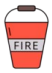	=	1
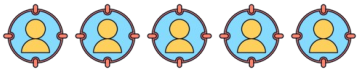	=	5
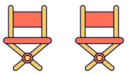	=	2
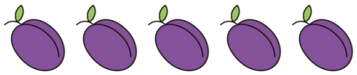	=	5
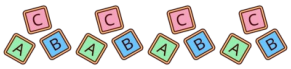	=	4