Telle tall 1 til 5

StudentName: _____ ExamDate: _____ ExamScore: ____

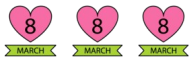	=	
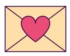	=	
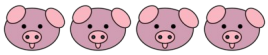	=	
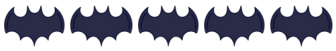	=	
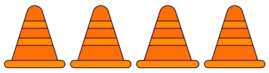	=	
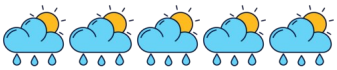	=	
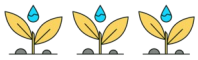	=	
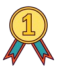	=	
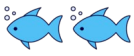	=	
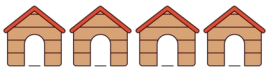	=	