Telle tall 1 til 10

StudentName: _____ ExamDate: _____ ExamScore: ____

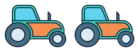	=	
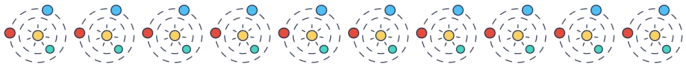	=	
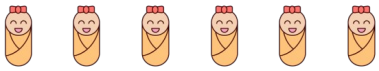	=	
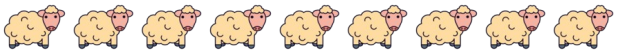	=	
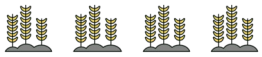	=	
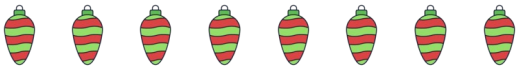	=	
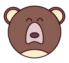	=	
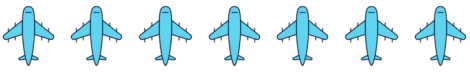	=	
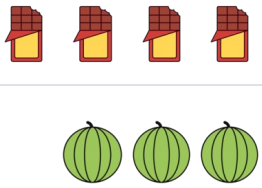	=	
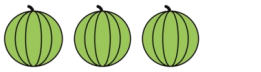	=	

Telle tall 1 til 10

StudentName: _____ ExamDate: _____ ExamScore: ____

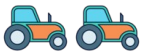	=	2
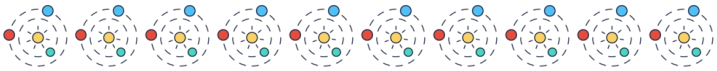	=	10
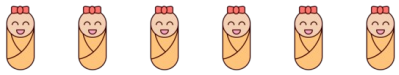	=	6
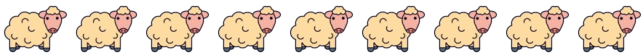	=	9
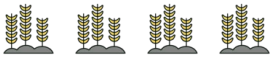	=	4
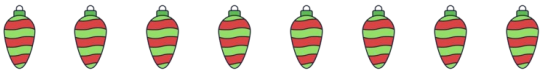	=	8
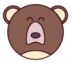	=	1
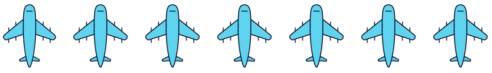	=	7
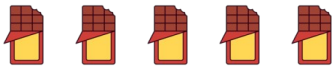	=	5
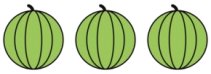	=	3