Addisjon opptil 5(bilder)

Navn: _____ Dato: _____ Poeng: _____

2	+	1	=	
1	+	3	=	
2	+	2	=	
4	+	1	=	
2	+	2	=	
1	+	3	=	
2	+	3	=	
2	+	1	=	
3	+	2	=	
3	+	1	=	

Addisjon opptil 5(bilder)

Navn: _____ Dato: _____ Poeng: _____

2	+	1	=	3
1	+	3	=	4
2	+	2	=	4
4	+	1	=	5
2	+	2	=	4
1	+	3	=	4
2	+	3	=	5
2	+	1	=	3
3	+	2	=	5
3	+	1	=	4