Addisjon opptil 10(bilder)

Navn: _____ Dato: _____ Poeng: _____

2	+	8	=	
3	+	1	=	
6	+	1	=	
4	+	3	=	
6	+	2	=	
1	+	8	=	
6	+	4	=	
3	+	3	=	
5	+	1	=	
2	+	4	=	

Addisjon opptil 10(bilder)

Navn: _____ Dato: _____ Poeng: _____

2	+	8	=	10
3	+	1	=	4
6	+	1	=	7
4	+	3	=	7
6	+	2	=	8
1	+	8	=	9
6	+	4	=	10
3	+	3	=	6
5	+	1	=	6
2	+	4	=	6