Addisjon opptil 10(bilder)

Navn: _____ Dato: _____ Poeng: _____

6	+	2	=	
2	+	4	=	
2	+	1	=	
5	+	2	=	
1	+	3	=	
6	+	4	=	
3	+	1	=	
2	+	6	=	
5	+	3	=	
7	+	3	=	