Addisjon opptil 10(bilder)

Navn: _____ Dato: _____ Poeng: _____

2	+	7	=	
5	+	3	=	
3	+	3	=	
2	+	1	=	
4	+	6	=	
7	+	3	=	
6	+	4	=	
3	+	6	=	
5	+	2	=	
7	+	1	=	

Addisjon opptil 10(bilder)

Navn: _____ Dato: _____ Poeng: _____

2	+	7	=	9
5	+	3	=	8
3	+	3	=	6
2	+	1	=	3
4	+	6	=	10
7	+	3	=	10
6	+	4	=	10
3	+	6	=	9
5	+	2	=	7
7	+	1	=	8