Addisjon opptil 10(bilder)

Navn: _____ Dato: _____ Poeng: _____

5	+	5	=	
6	+	3	=	
4	+	4	=	
2	+	5	=	
2	+	3	=	
3	+	5	=	
2	+	4	=	
6	+	2	=	
6	+	1	=	
1	+	5	=	

Addisjon opptil 10(bilder)

Navn: _____ Dato: _____ Poeng: _____

5	+	5	=	10
6	+	3	=	9
4	+	4	=	8
2	+	5	=	7
2	+	3	=	5
3	+	5	=	8
2	+	4	=	6
6	+	2	=	8
6	+	1	=	7
1	+	5	=	6