Addisjon opptil 10(bilder)

Navn: _____ Dato: _____ Poeng: _____

2	+	7	=	
1	+	7	=	
2	+	3	=	
1	+	2	=	
2	+	1	=	
2	+	2	=	
4	+	6	=	
3	+	2	=	
6	+	1	=	
4	+	2	=	

Addisjon opptil 10(bilder)

Navn: _____ Dato: _____ Poeng: _____

2	+	7	=	9
1	+	7	=	8
2	+	3	=	5
1	+	2	=	3
2	+	1	=	3
2	+	2	=	4
4	+	6	=	10
3	+	2	=	5
6	+	1	=	7
4	+	2	=	6