Addisjon opptil 10(bilder)

Navn: _____ Dato: _____ Poeng: _____

4	+	3	=	
2	+	4	=	
1	+	5	=	
9	+	1	=	
1	+	4	=	
5	+	1	=	
2	+	6	=	
2	+	5	=	
1	+	6	=	
6	+	3	=	

Addisjon opptil 10(bilder)

Navn: _____ Dato: _____ Poeng: _____

4	+	3	=	7
2	+	4	=	6
1	+	5	=	6
9	+	1	=	10
1	+	4	=	5
5	+	1	=	6
2	+	6	=	8
2	+	5	=	7
1	+	6	=	7
6	+	3	=	9