Addisjon opptil 10(bilder)

Navn: _____ Dato: _____ Poeng: _____

2	+	5	=	
2	+	4	=	
3	+	6	=	
6	+	2	=	
1	+	9	=	
1	+	3	=	
7	+	2	=	
5	+	5	=	
1	+	4	=	
7	+	1	=	

Addisjon opptil 10(bilder)

Navn: _____ Dato: _____ Poeng: _____

2	+	5	=	7
2	+	4	=	6
3	+	6	=	9
6	+	2	=	8
1	+	9	=	10
1	+	3	=	4
7	+	2	=	9
5	+	5	=	10
1	+	4	=	5
7	+	1	=	8