Addisjon opptil 10(bilder)

Navn: _____ Dato: _____ Poeng: _____

2	+	8	=	
2	+	6	=	
3	+	6	=	
6	+	4	=	
3	+	7	=	
6	+	2	=	
4	+	5	=	
2	+	4	=	
3	+	2	=	
3	+	5	=	

Addisjon opptil 10(bilder)

Navn: _____ Dato: _____ Poeng: _____

2	+	8	=	10
2	+	6	=	8
3	+	6	=	9
6	+	4	=	10
3	+	7	=	10
6	+	2	=	8
4	+	5	=	9
2	+	4	=	6
3	+	2	=	5
3	+	5	=	8