Addisjon opptil 10(bilder)

Navn: _____ Dato: _____ Poeng: _____

6	+	4	=	
5	+	4	=	
7	+	3	=	
2	+	4	=	
8	+	1	=	
3	+	6	=	
1	+	2	=	
6	+	3	=	
5	+	1	=	
1	+	8	=	

Addisjon opptil 10(bilder)

Navn: _____ Dato: _____ Poeng: _____

6	+	4	=	10
5	+	4	=	9
7	+	3	=	10
2	+	4	=	6
8	+	1	=	9
3	+	6	=	9
1	+	2	=	3
6	+	3	=	9
5	+	1	=	6
1	+	8	=	9