10までの足し算(絵)

名前: _____ 日にち: _____ スコア: _____

3	+	1	=	
1	+	2	=	
1	+	4	=	
2	+	2	=	
4	+	3	=	
3	+	4	=	
1	+	8	=	
4	+	2	=	
3	+	5	=	
1	+	1	=	

10までの足し算(絵)

名前: _____ 日にち: _____ スコア: _____

3	+	1	=	4
1	+	2	=	3
1	+	4	=	5
2	+	2	=	4
4	+	3	=	7
3	+	4	=	7
1	+	8	=	9
4	+	2	=	6
3	+	5	=	8
1	+	1	=	2