Contando i numeri da 1 a 20

Nome: _____ Data: _____ Punteggio: _____

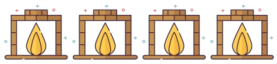	=	
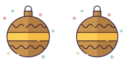	=	
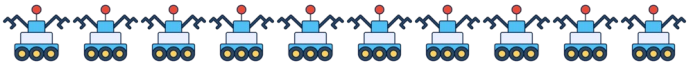	=	
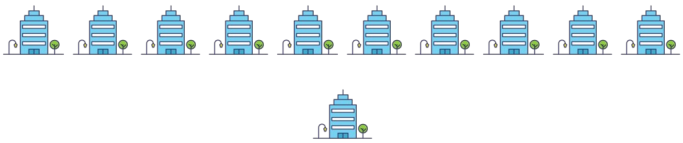	=	
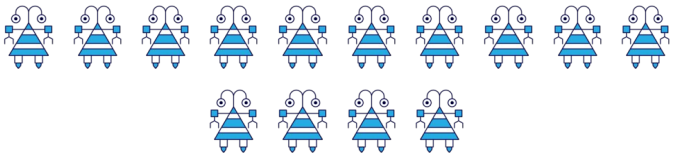	=	
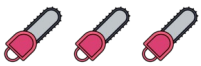	=	
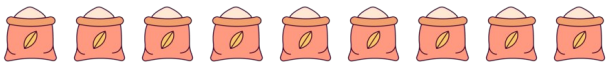	=	
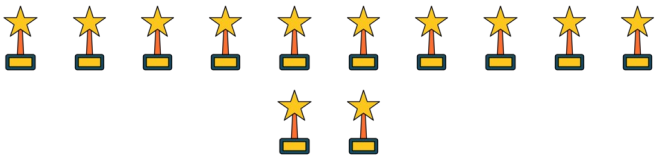	=	
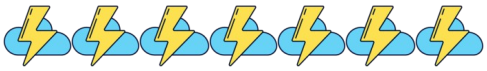	=	
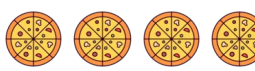	=	

Contando i numeri da 1 a 20

Nome: _____ Data: _____ Punteggio: _____

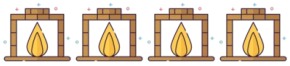	=	4
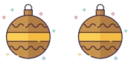	=	2
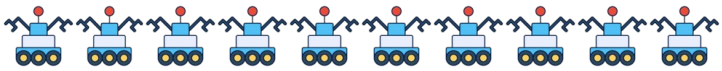	=	10
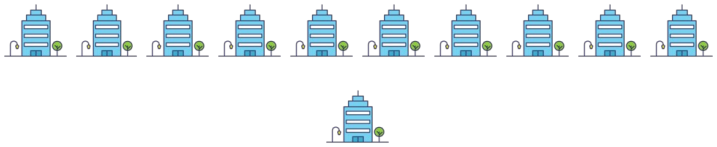	=	11
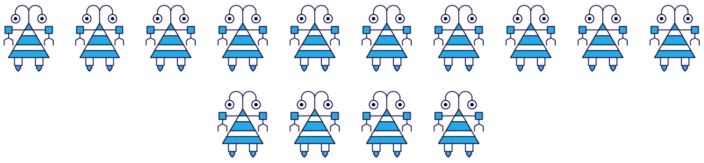	=	14
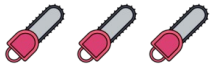	=	3
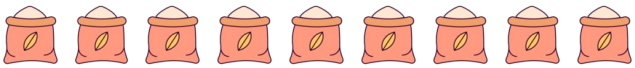	=	9
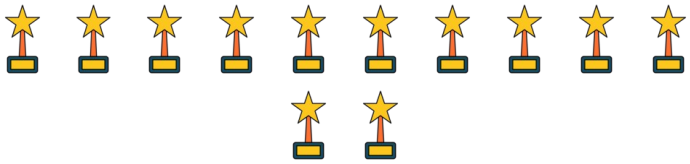	=	12
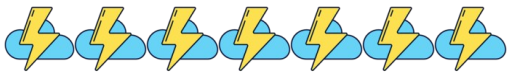	=	7
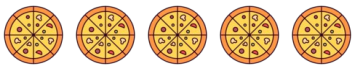	=	5