Contando i numeri da 1 a 20

Nome: _____ Data: _____ Punteggio: _____

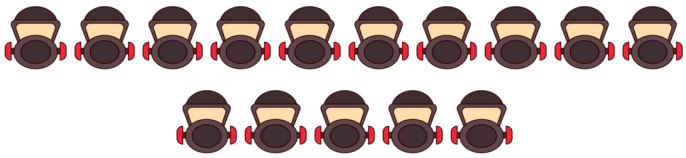	=	
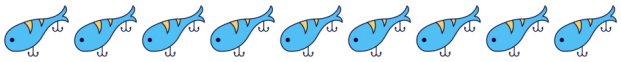	=	
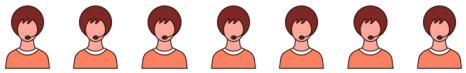	=	
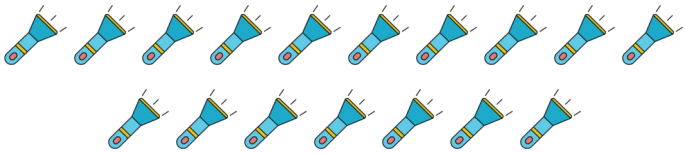	=	
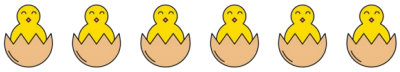	=	
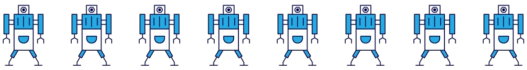	=	
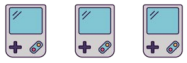	=	
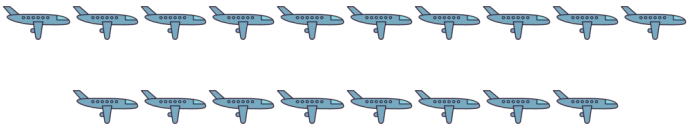	=	
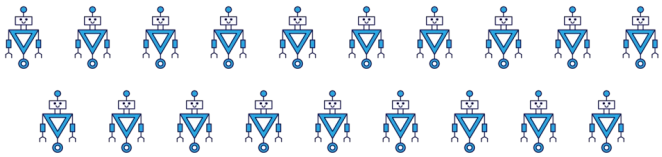	=	
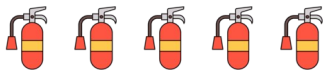	=	

Contando i numeri da 1 a 20

Nome: _____ Data: _____ Punteggio: _____

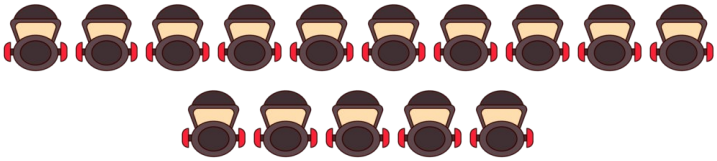	=	15
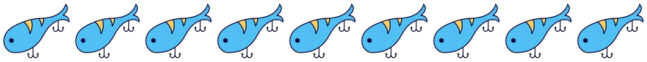	=	9
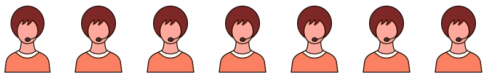	=	7
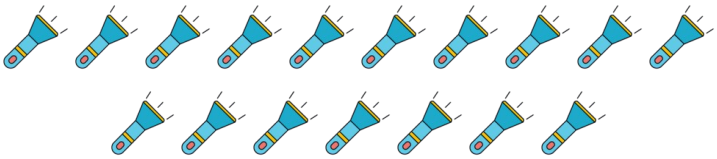	=	17
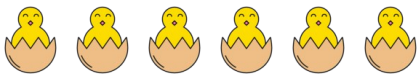	=	6
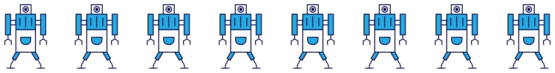	=	8
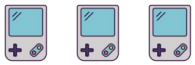	=	3
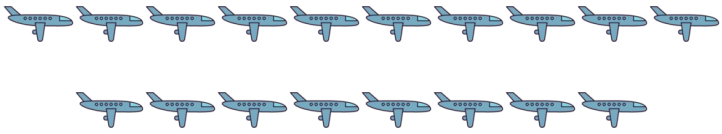	=	18
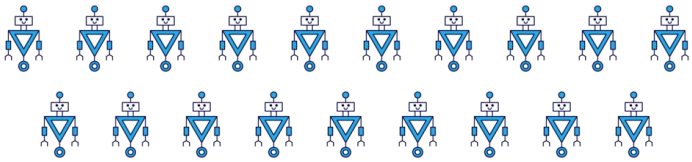	=	19
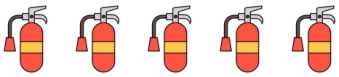	=	5