Contando i numeri da 1 a 20

Nome: _____ Data: _____ Punteggio: _____

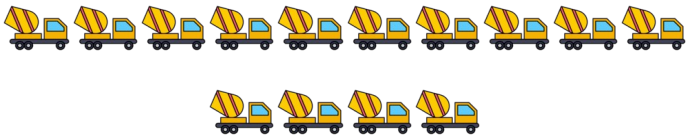	=	
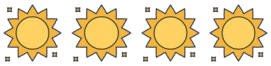	=	
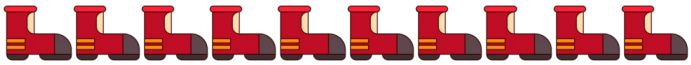	=	
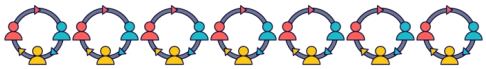	=	
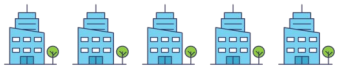	=	
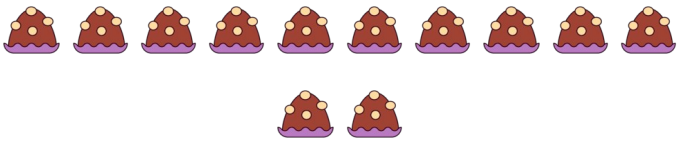	=	
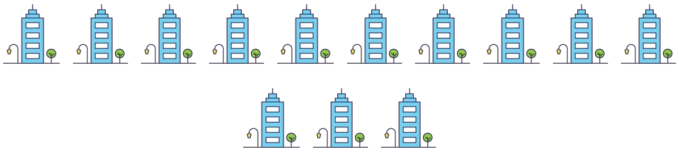	=	
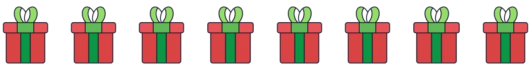	=	
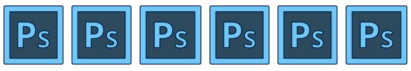	=	
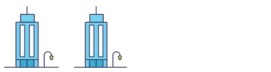	=	

Contando i numeri da 1 a 20

Nome: _____ Data: _____ Punteggio: _____

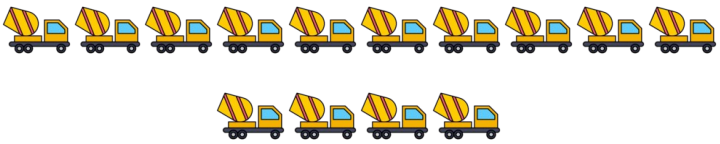	=	14
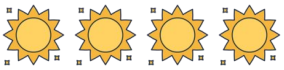	=	4
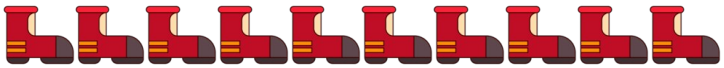	=	10
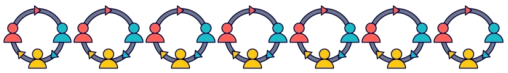	=	7
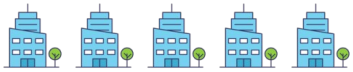	=	5
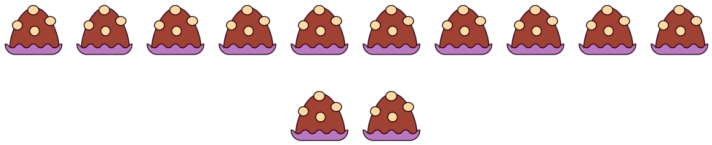	=	12
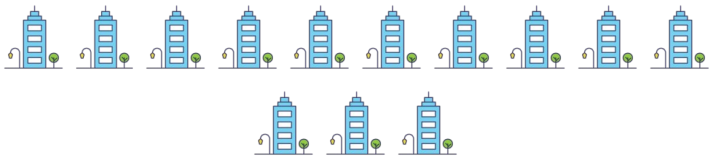	=	13
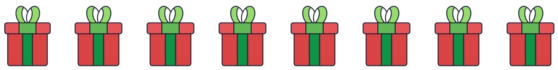	=	8
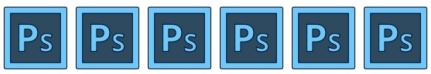	=	6
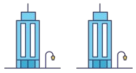	=	2