Numeroiden laskeminen 1-5

Nimi: _____ Päivämäärä: _____ Pisteet: ____

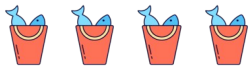	=	
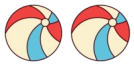	=	
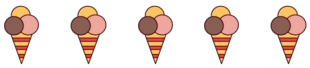	=	
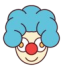	=	
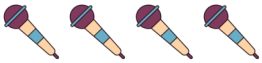	=	
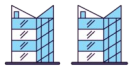	=	
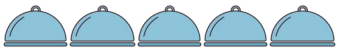	=	
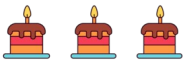	=	
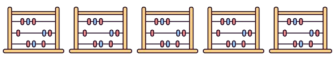	=	
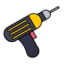	=	

Numeroiden laskeminen 1-5

Nimi: _____ Päivämäärä: _____ Pisteet: ____

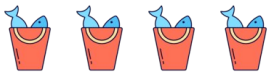	=	4
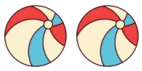	=	2
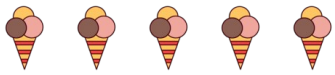	=	5
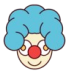	=	1
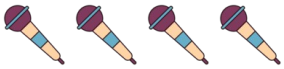	=	4
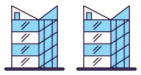	=	2
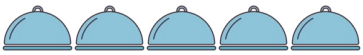	=	5
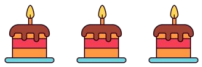	=	3
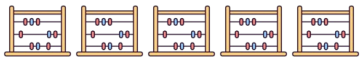	=	5
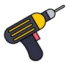	=	1