Numeroiden laskeminen 1-5

Nimi: _____ Päivämäärä: _____ Pisteet: ____

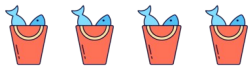	=	
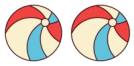	=	
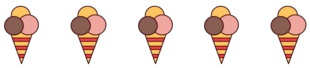	=	
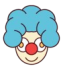	=	
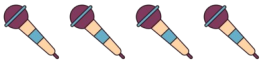	=	
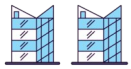	=	
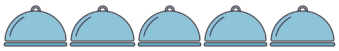	=	
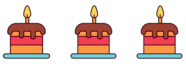	=	
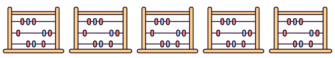	=	
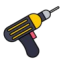	=	