Numeroiden laskeminen 1-20

Nimi: _____ Päivämäärä: _____ Pisteet: ____

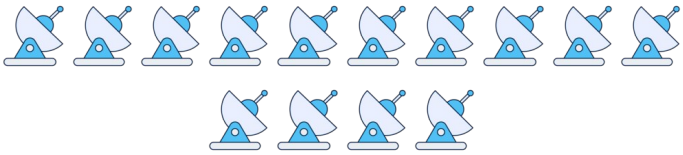	=	
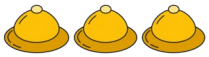	=	
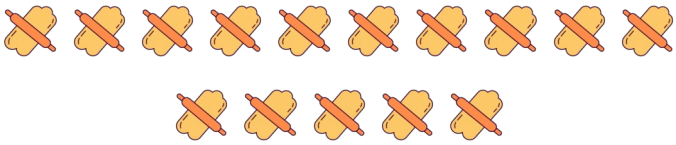	=	
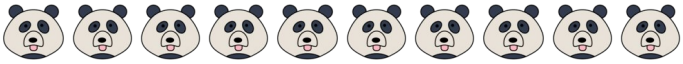	=	
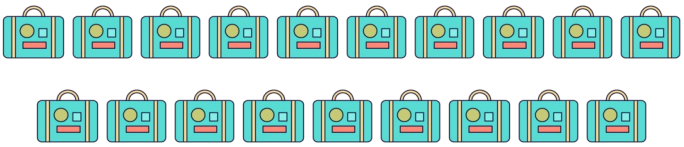	=	
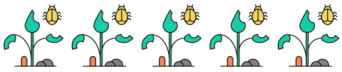	=	
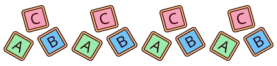	=	
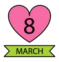	=	
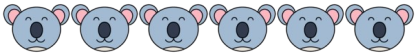	=	
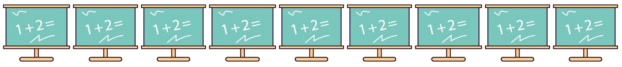	=	

Numeroiden laskeminen 1-20

Nimi: _____ Päivämäärä: _____ Pisteet: ____

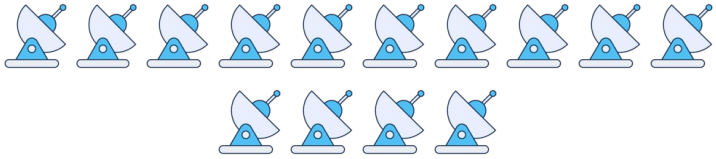	=	14
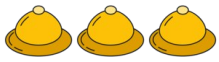	=	3
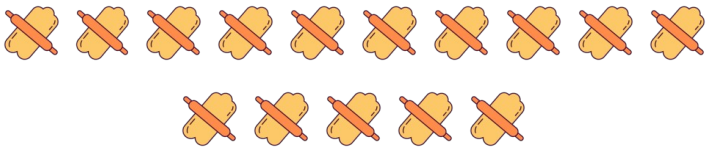	=	15
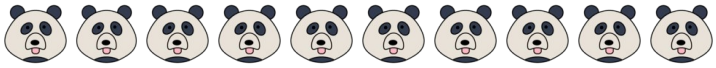	=	10
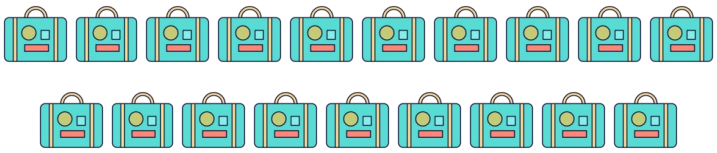	=	19
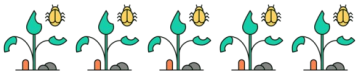	=	5
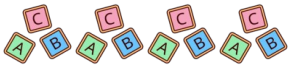	=	4
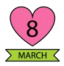	=	1
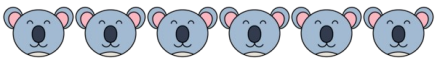	=	6
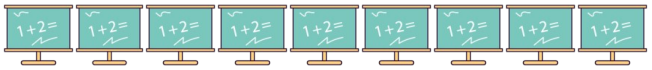	=	9