Numeroiden laskeminen 1-10

Nimi: _____ Päivämäärä: _____ Pisteet: ____

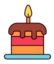	=	
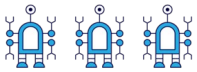	=	
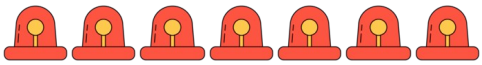	=	
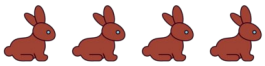	=	
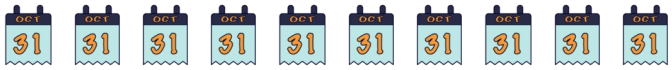	=	
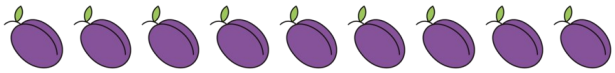	=	
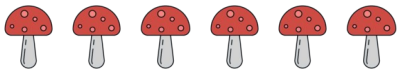	=	
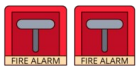	=	
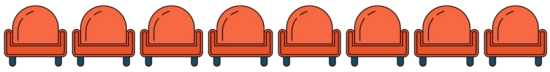	=	
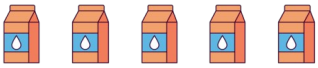	=	

Numeroiden laskeminen 1-10

Nimi: _____ Päivämäärä: _____ Pisteet: ____

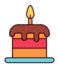	=	1
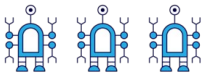	=	3
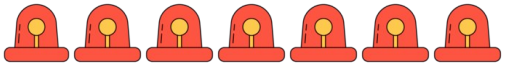	=	7
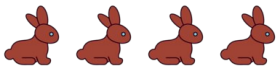	=	4
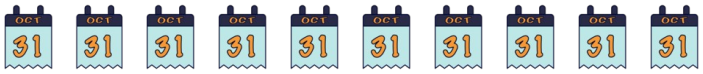	=	10
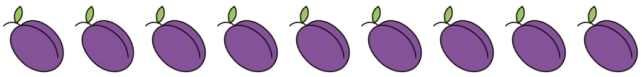	=	9
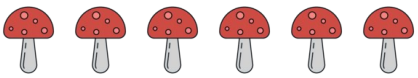	=	6
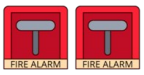	=	2
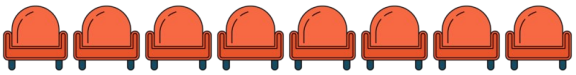	=	8
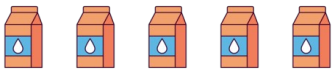	=	5