Lisäys enintään 5(kuvia)

Nimi: _____ Päivämäärä: _____ Pisteet: _____

2	+	3	=	
4	+	1	=	
1	+	4	=	
2	+	2	=	
3	+	2	=	
2	+	2	=	
1	+	3	=	
3	+	2	=	
2	+	1	=	
3	+	1	=	

Lisäys enintään 5(kuvia)

Nimi: _____ Päivämäärä: _____ Pisteet: _____

2	+	3	=	5
4	+	1	=	5
1	+	4	=	5
2	+	2	=	4
3	+	2	=	5
2	+	2	=	4
1	+	3	=	4
3	+	2	=	5
2	+	1	=	3
3	+	1	=	4