Lisäys enintään 10(kuvia)

Nimi: _____ Päivämäärä: _____ Pisteet: _____

4	+	6	=	
4	+	3	=	
8	+	1	=	
3	+	5	=	
3	+	7	=	
2	+	8	=	
5	+	3	=	
7	+	2	=	
2	+	6	=	
4	+	4	=	

Lisäys enintään 10(kuvia)

Nimi: _____ Päivämäärä: _____ Pisteet: _____

4	+	6	=	10
4	+	3	=	7
8	+	1	=	9
3	+	5	=	8
3	+	7	=	10
2	+	8	=	10
5	+	3	=	8
7	+	2	=	9
2	+	6	=	8
4	+	4	=	8