Lisäys enintään 10(kuvia)

Nimi: _____ Päivämäärä: _____ Pisteet: _____

2	+	6	=	
2	+	5	=	
2	+	1	=	
1	+	1	=	
2	+	4	=	
2	+	8	=	
8	+	2	=	
2	+	3	=	
4	+	5	=	
3	+	2	=	

Lisäys enintään 10(kuvia)

Nimi: _____ Päivämäärä: _____ Pisteet: _____

2	+	6	=	8
2	+	5	=	7
2	+	1	=	3
1	+	1	=	2
2	+	4	=	6
2	+	8	=	10
8	+	2	=	10
2	+	3	=	5
4	+	5	=	9
3	+	2	=	5