Contar números del 1 al 5

Nombre: _____ Fecha: _____ Puntuación: _____

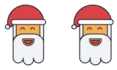	=	
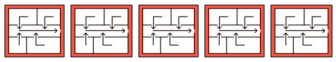	=	
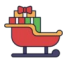	=	
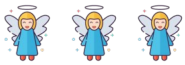	=	
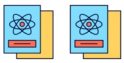	=	
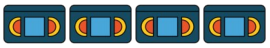	=	
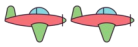	=	
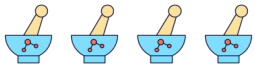	=	
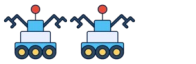	=	
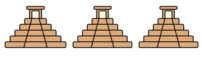	=	

Contar números del 1 al 5

Nombre: _____ Fecha: _____ Puntuación: _____

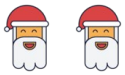	=	2
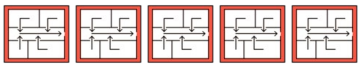	=	5
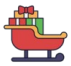	=	1
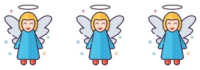	=	3
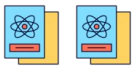	=	2
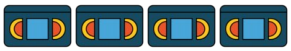	=	4
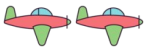	=	2
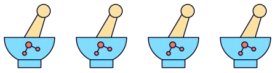	=	4
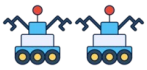	=	2
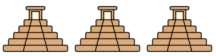	=	3