Counting Numbers 1 to 10

Name: _____ Date: _____ Score: _____

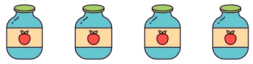	=	
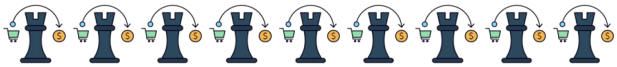	=	
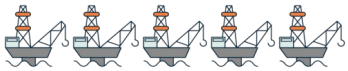	=	
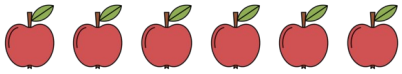	=	
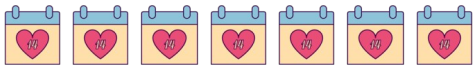	=	
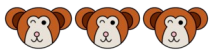	=	
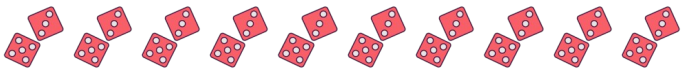	=	
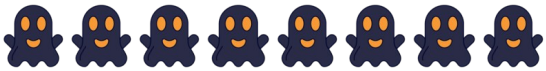	=	
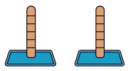	=	
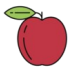	=	

Counting Numbers 1 to 10

Name: _____ Date: _____ Score: _____

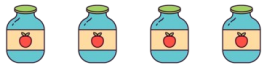	=	4
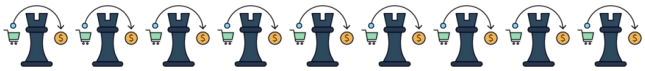	=	9
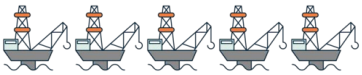	=	5
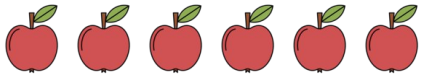	=	6
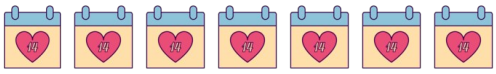	=	7
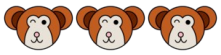	=	3
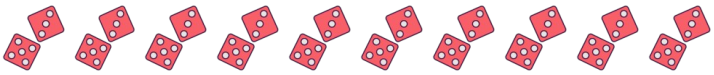	=	10
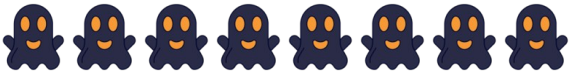	=	8
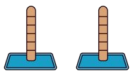	=	2
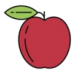	=	1