Counting Numbers Up to 5

Name: _____ Date: _____ Score: _____

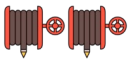	=	
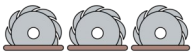	=	
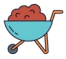	=	
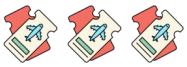	=	
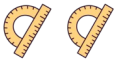	=	
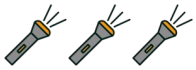	=	
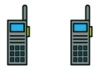	=	
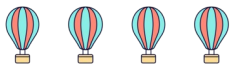	=	
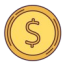	=	
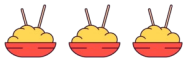	=	

Counting Numbers Up to 5

Name: _____ Date: _____ Score: _____

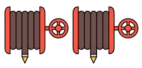	=	2
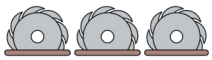	=	3
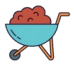	=	1
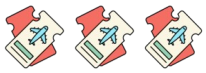	=	3
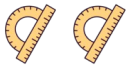	=	2
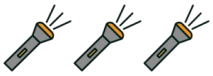	=	3
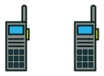	=	2
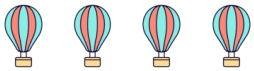	=	4
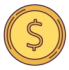	=	1
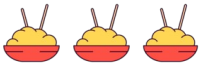	=	3