Counting Numbers Up to 5

Name: _____ Date: _____ Score: _____

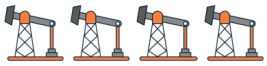	=	
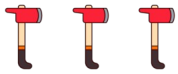	=	
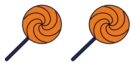	=	
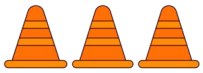	=	
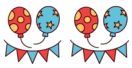	=	
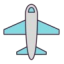	=	
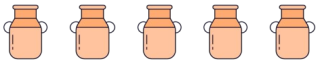	=	
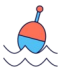	=	
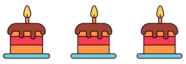	=	
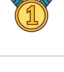	=	